MULTIPLE CHOICE. Choose the one alternative that best completes the statement or answers the question.

Find the perimeter.

1) 1) _____

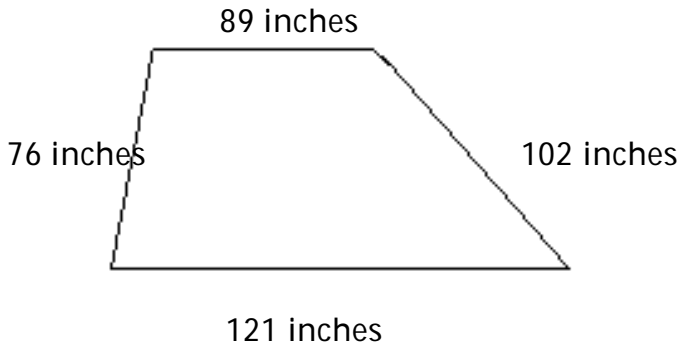

A) 299 in. B) 382 in. C) 388 in. D) 356 in.

2) 2) _____

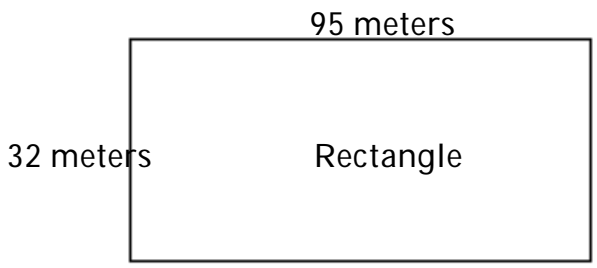

A) 222 m B) 3040 m C) 254 m D) 127 m

3) 3) _____

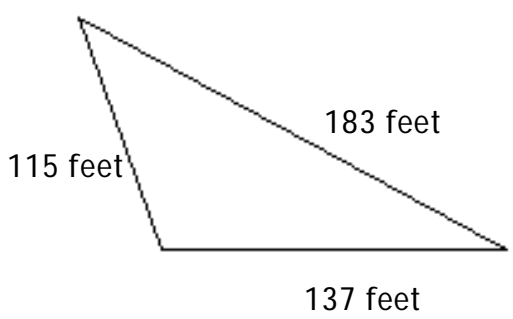

A) 25,369 ft B) 425 ft C) 298 ft D) 435 ft

4) 4) _____

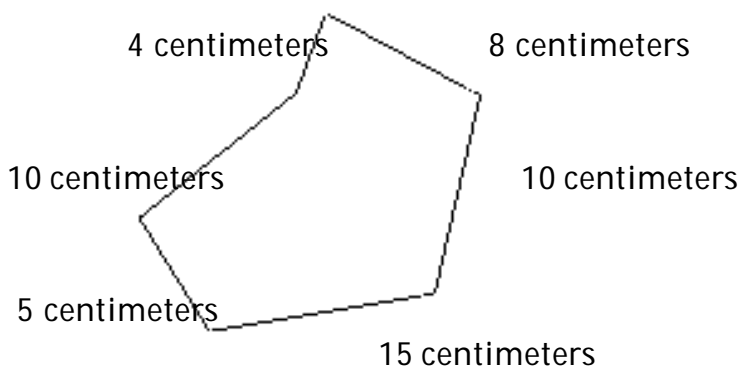

A) 42 cm B) 44 cm C) 57 cm D) 52 cm

5) 5) _____

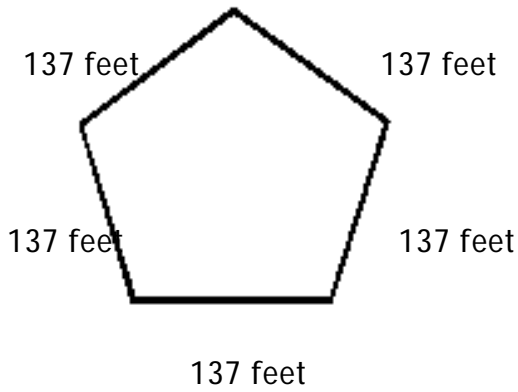

A) 700 ft B) 18,769 ft C) 822 ft D) 685 ft

6) 6) _____

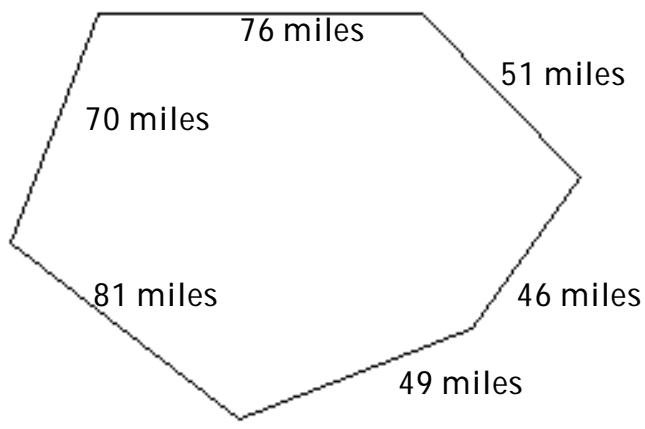

A) 303 mi B) 373 mi C) 393 mi D) 449 mi

Answer Key
Testname: 1.4 PERIMETER 1

1) C
2) C
3) D
4) D
5) D
6) B